Ritmik Sayabilme/Şekil Oluşturabilme

2 dakika

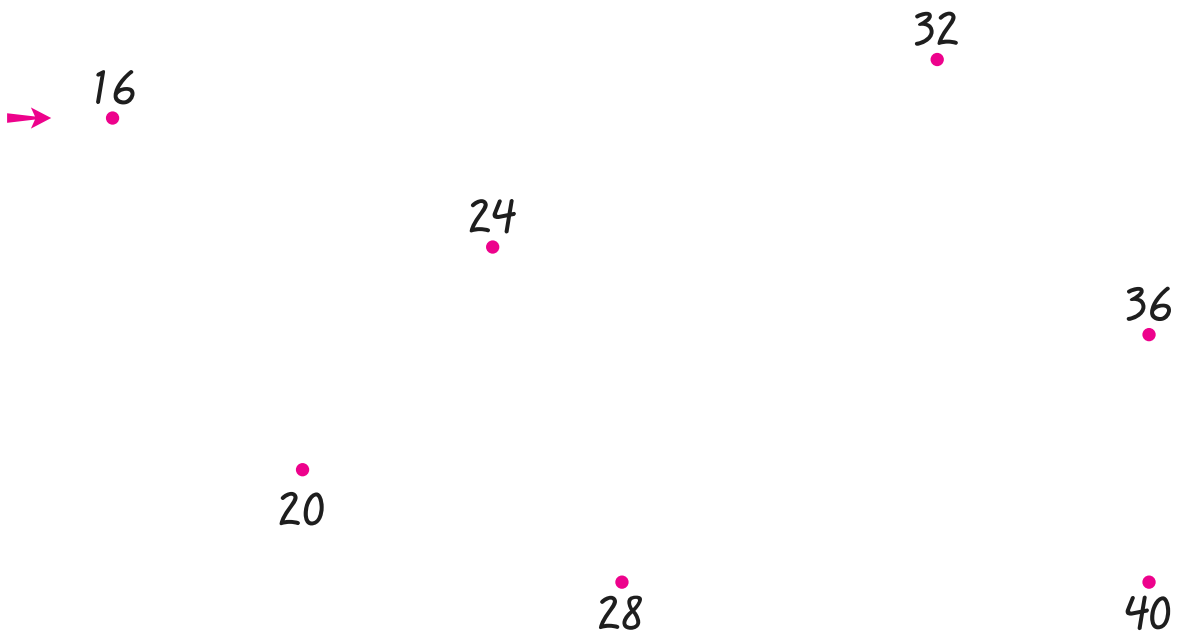

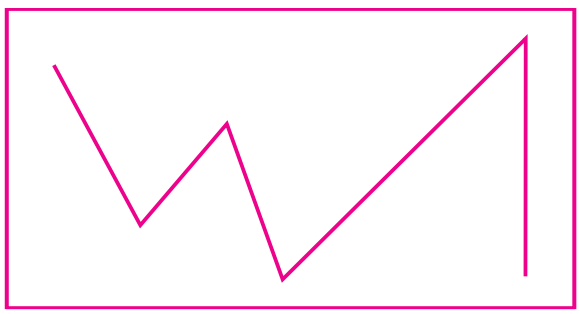

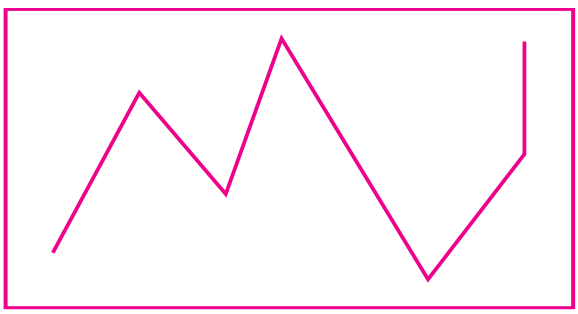

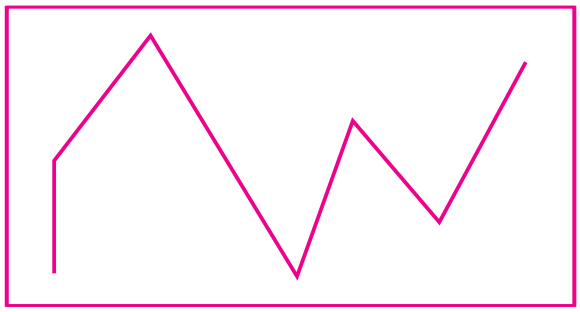

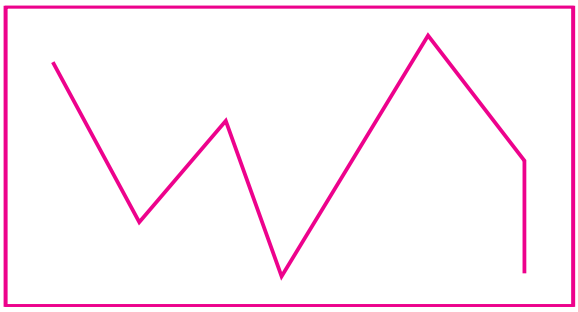

Aşağıdaki ritmik saymayı çizgi çizerek tamamlarsak hangi şeklin oluştuğunu bulalım, işaretleyelim.

Adı: ..... Soyadı: ..... No: .....