Farklı Bakabilme

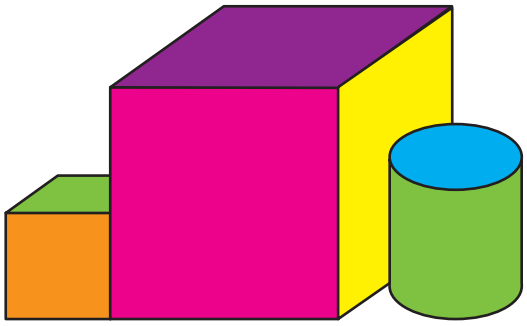

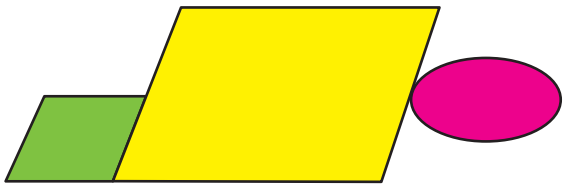

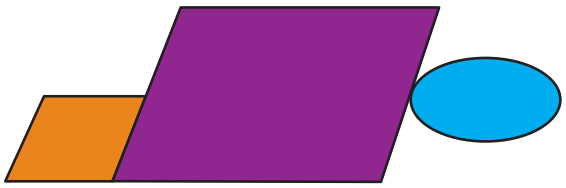

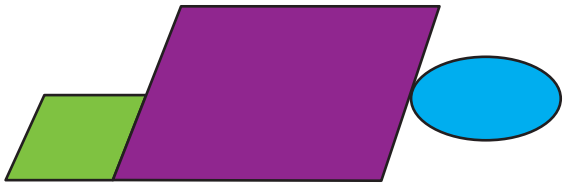

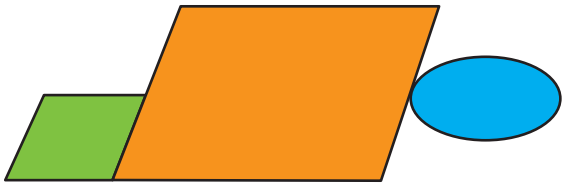

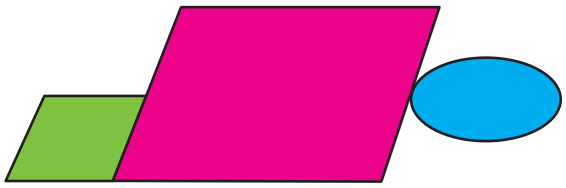

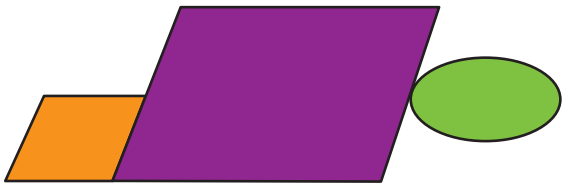

Üstteki yanyana konmuş cisimlerin yukarıdan görünüşü hangisidir? İşaretleyelim.

1 dakika

Adı: ..... Soyadı: ..... No: .....